Solar System Moon Challenge

Name:

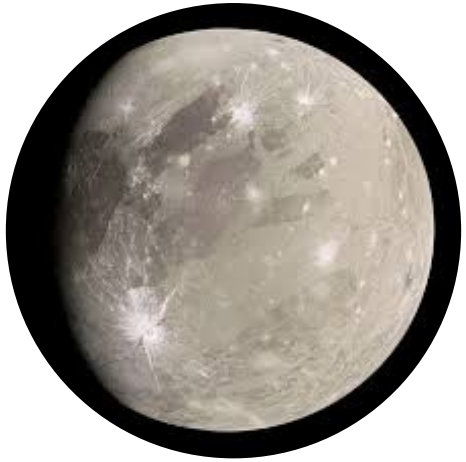

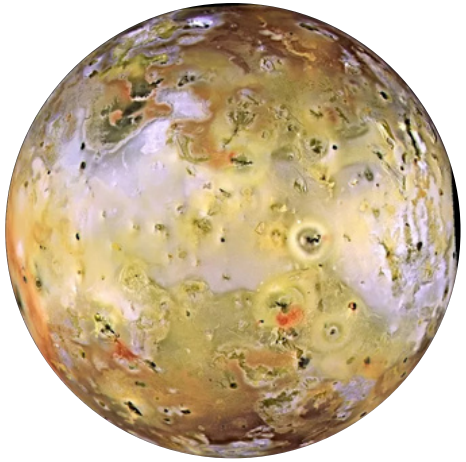

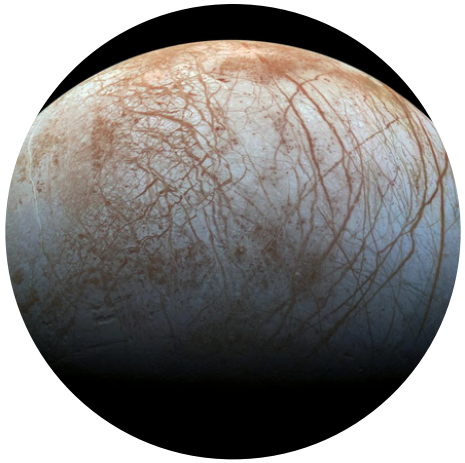

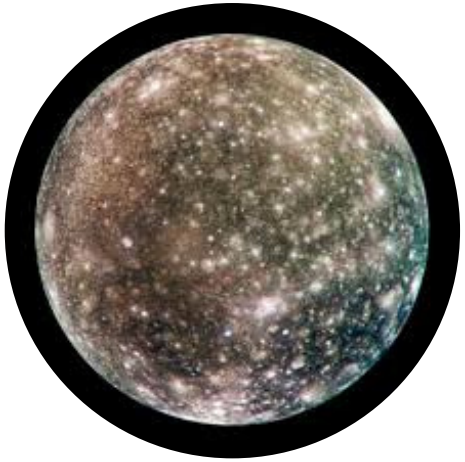

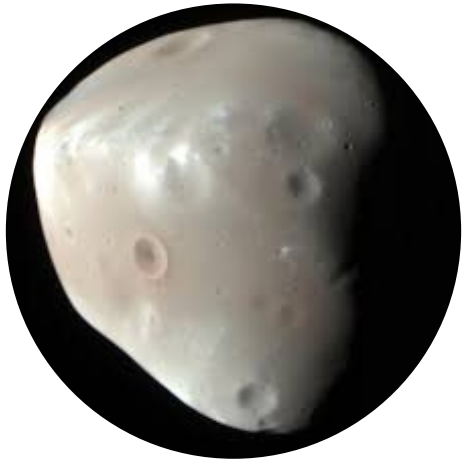

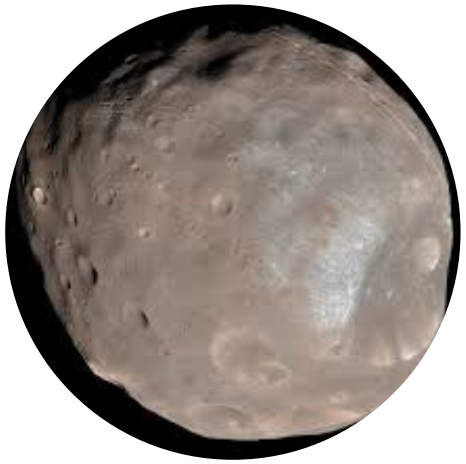

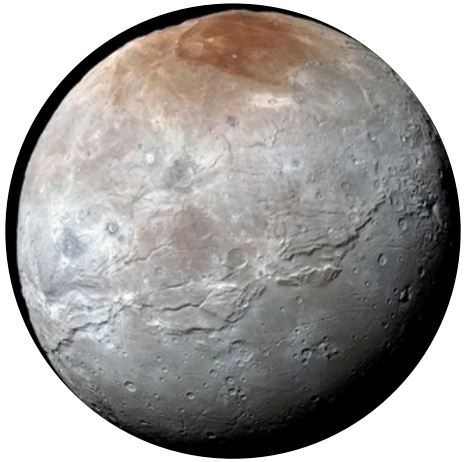

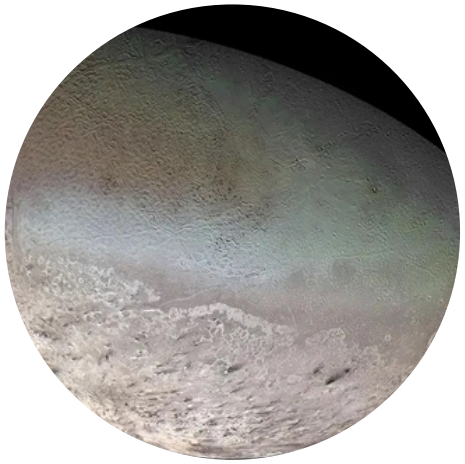

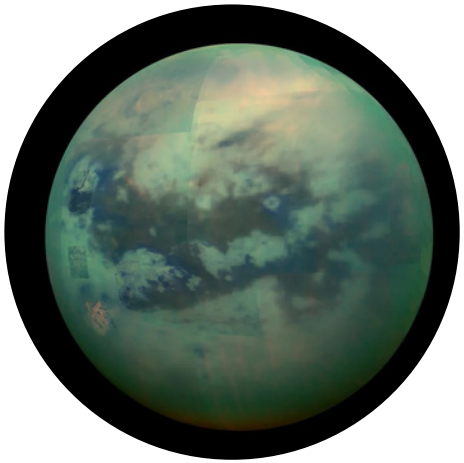

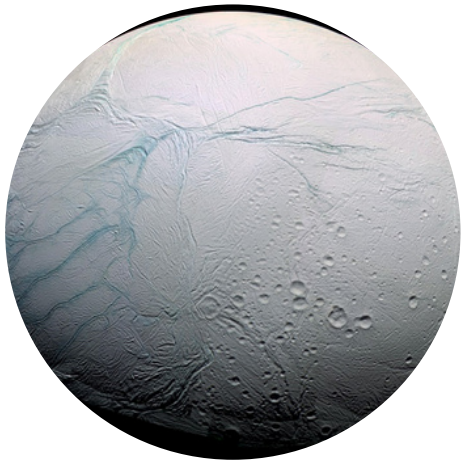

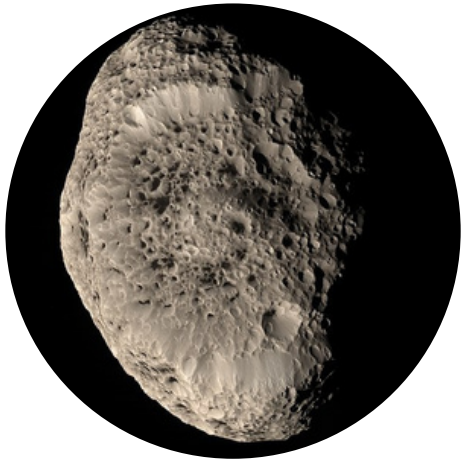

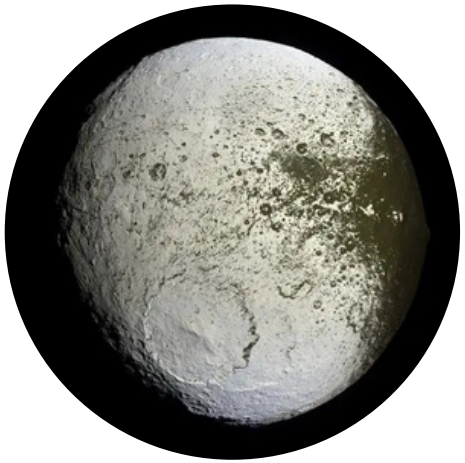

Challenge: Can you identify all of these moons in orbit around planets in our Solar System? You may need to use the internet to help.

Score: / 12

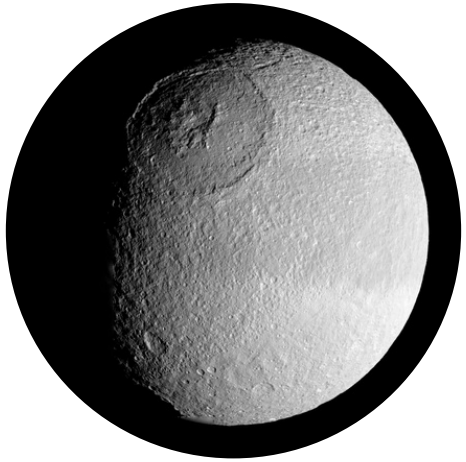

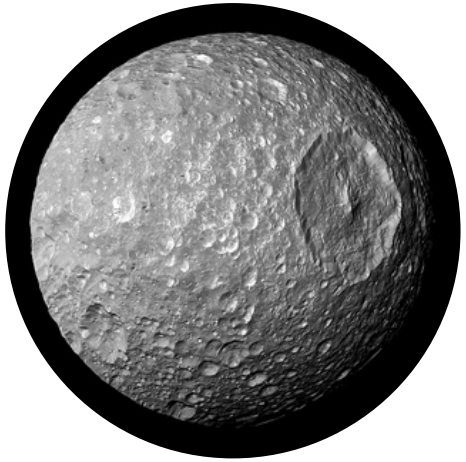

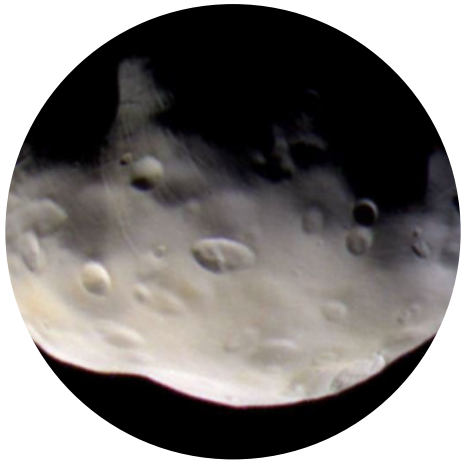

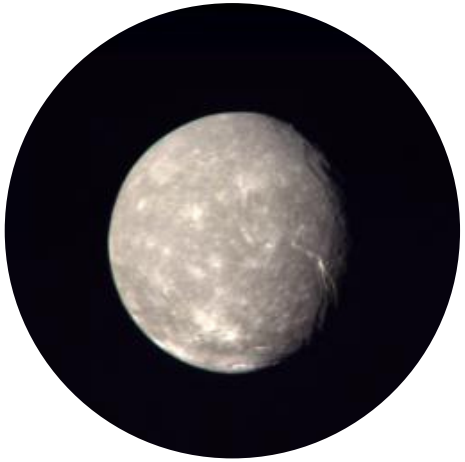

Bonus Round: For some extra points, try and name some of these more tricky moons.